Name _____ Date _____

Ocean Math

How many of each picture do you see? Add them up and write the number in the box!

3 + 2 = ☐

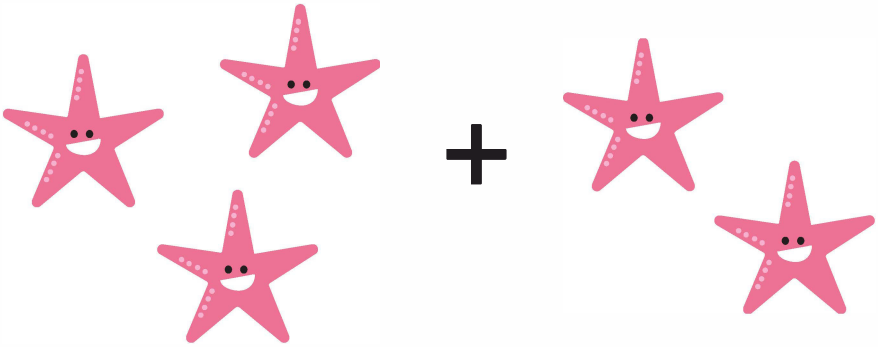

1 + 3 = ☐

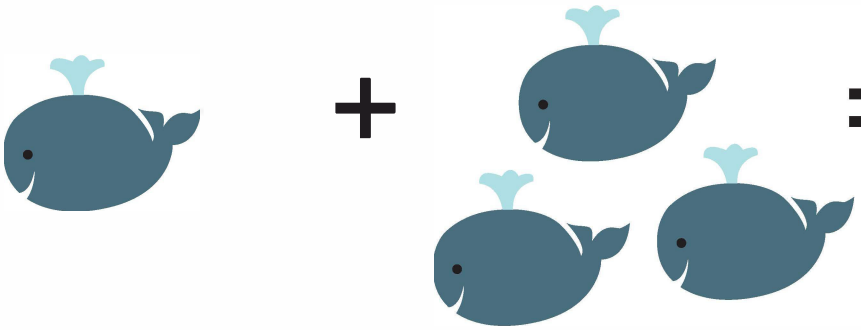

3 + 3 = ☐

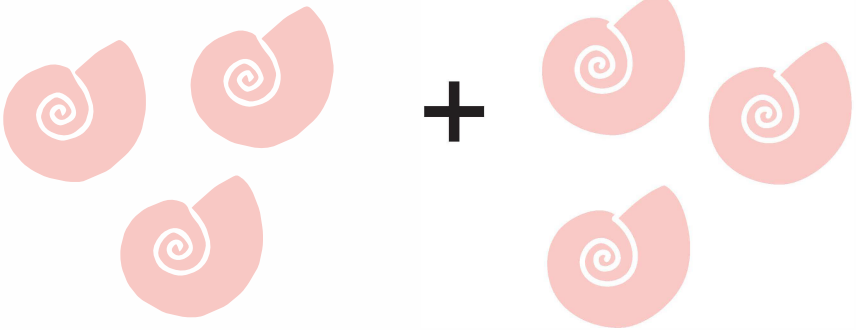